O.P. JINDAL SCHOOL, SAVITRI NAGAR, TAMNAR
Second Assessment (2022-2023)

Class: KG-I (A/B) **MM: 20**

Subject: Maths **Time: 1Hr. 30 minutes**

Name: _____ Roll No: _____ Date: 21/02/2023

Invigilator's Sign: _____ Marks obtained: _____ Examiner's Sign: _____

Q. I

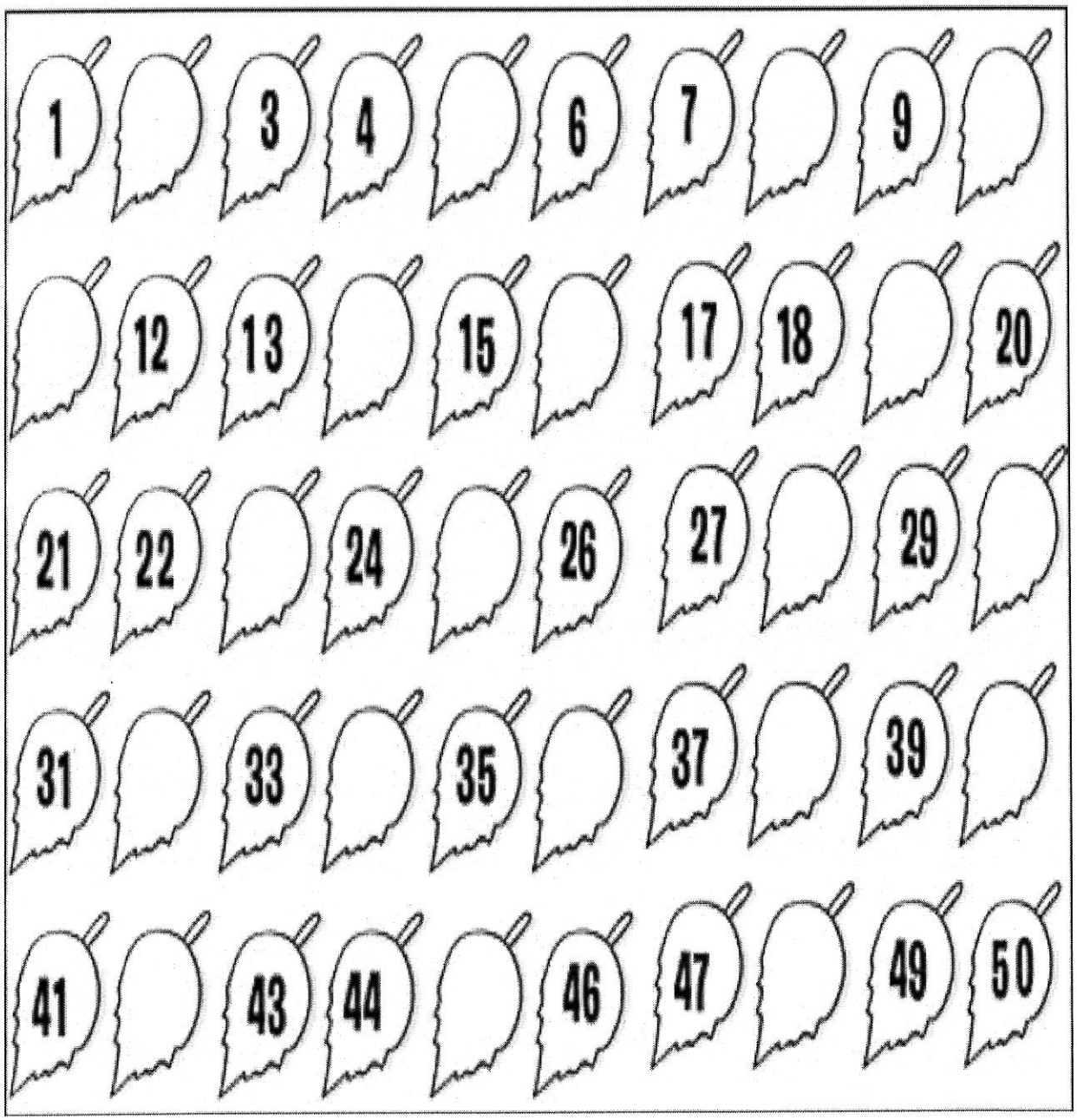

Fill in the missing numerals: **(1/2x 20= 10Marks)**

Q. II

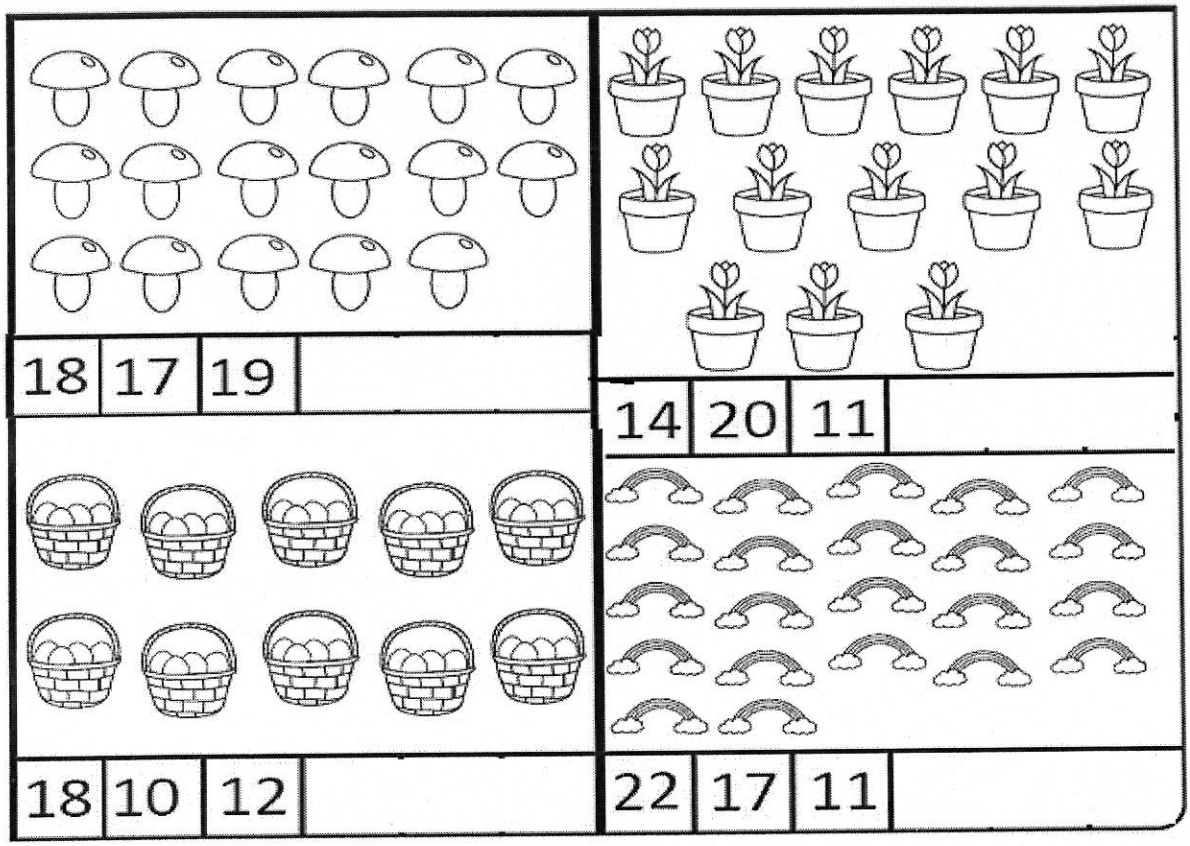

Count and circle the correct number: **(1/2x 4= 2 Marks)**

Q. III

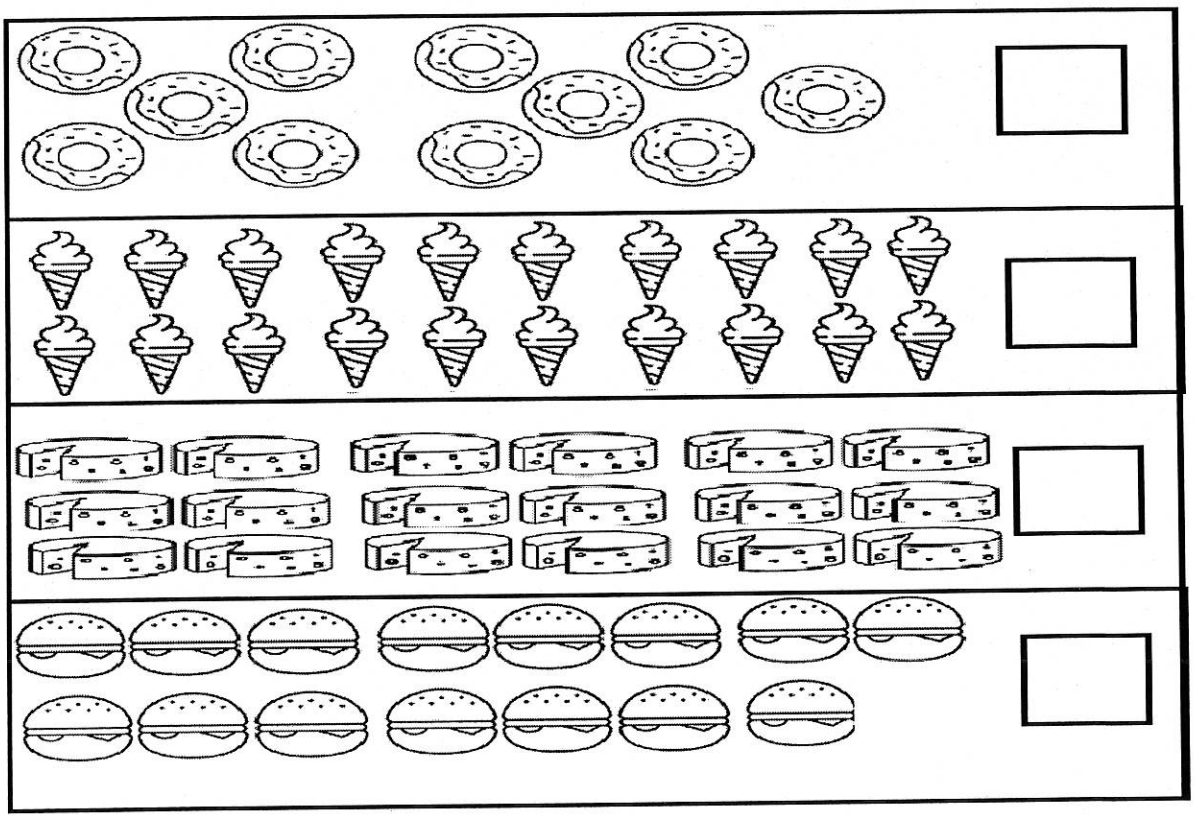

Count the objects and write the number: **(1/2x 4= 2 Marks)**

Q. IV What Comes: **(1/2x 6= 3 Marks)**

Before:

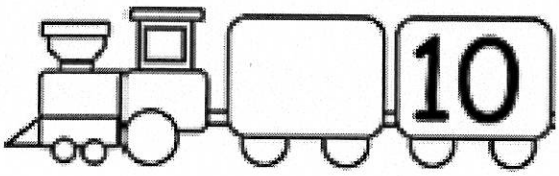

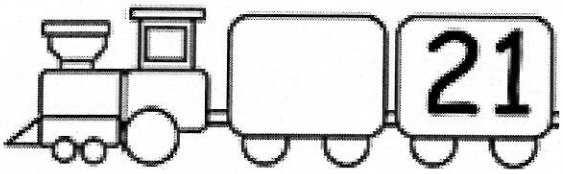

Between:

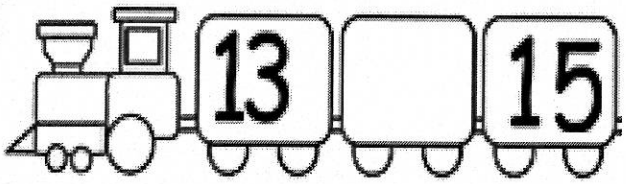

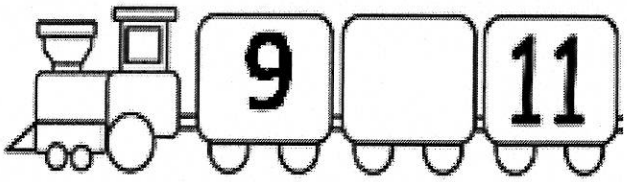

After:

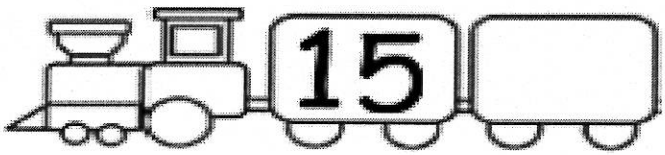

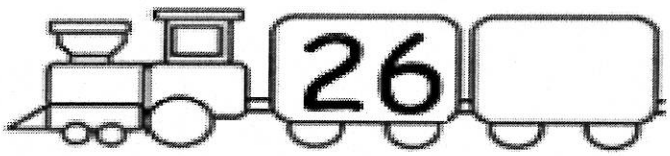

Q. V

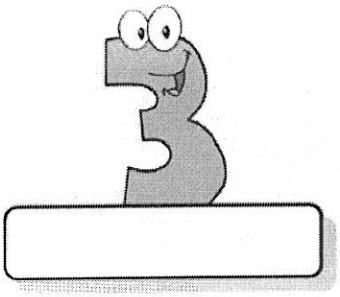

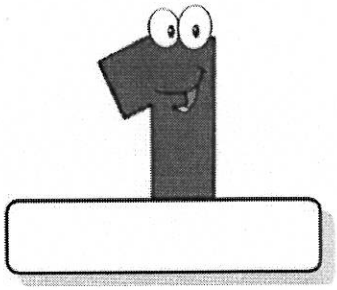

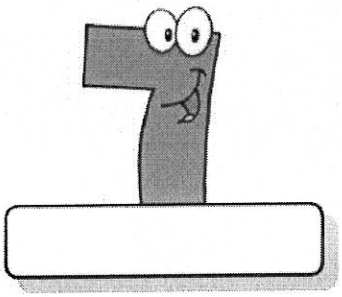

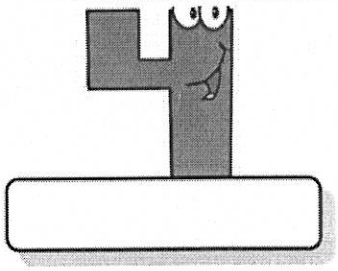

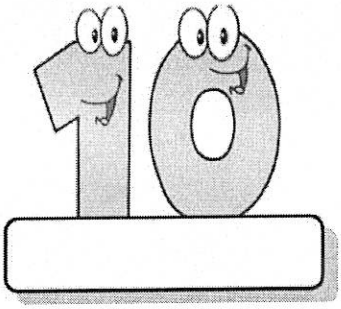

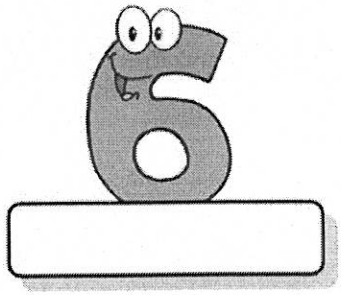

Write the number name of given numerals: **(1/2x 6= 3 Marks)**